4-H Animal Science
Non-Ownership Livestock Project

Unit II

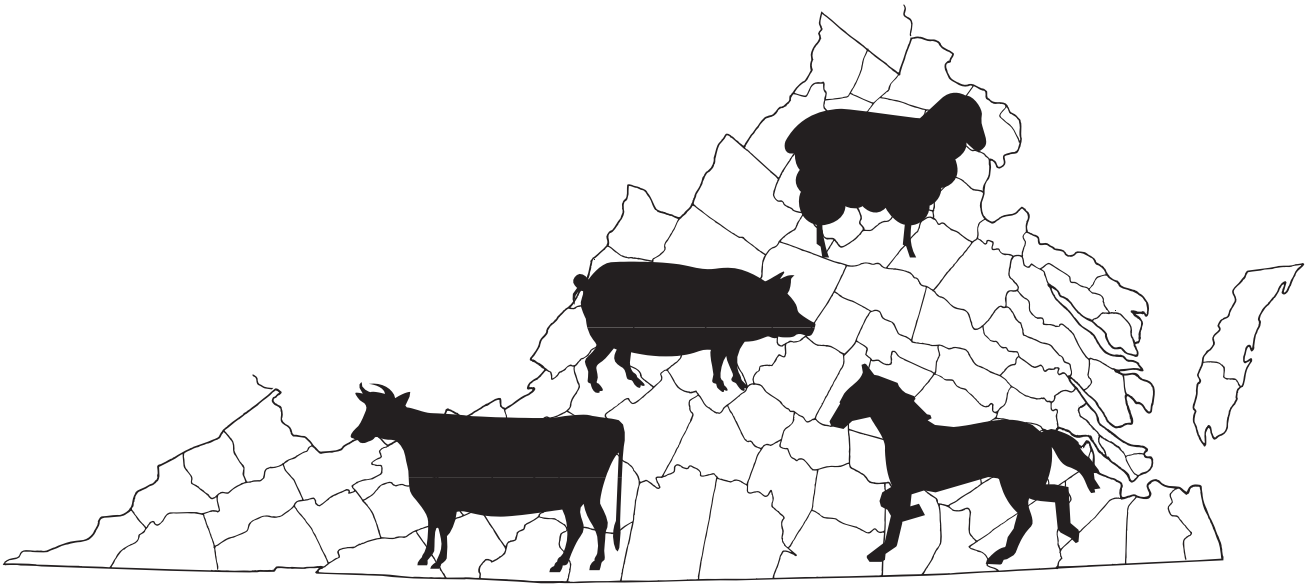

Name _____ Age _____ Club Year _____

Address _____

County or City _____

Name of Club _____

Name of Leader _____ Years in 4-H _____

REVISED 2004

PUBLICATION 380-124

Virginia Tech
VIRGINIA POLYTECHNIC INSTITUTE AND STATE UNIVERSITY

Virginia Cooperative Extension
Knowledge for the CommonWealth

VIRGINIA STATE UNIVERSITY

Animal Science Non-Ownership Livestock Project

Unit II

Jesse Ford, retired Animal Science Department, and
Steven Umberger, former Extension Specialist, Animal Science

Introduction

The Animal Science Project Units I, II, and III are designed for individual 4-H'ers and 4-H clubs that are interested in livestock but do not or cannot have animals of their own.

These are short-term projects and may be followed by other livestock and meats projects or by the Junior Stockman's Project.

These projects may be used in school clubs, community clubs, special project clubs, or on an individual basis.

Meats judging, livestock judging, or participation in the Junior Stockman's contest plus many other activities related to the livestock industry may all result from these Animal Science Projects.

Directions

This livestock project is designed for 4-H'ers of the suggested ages of 12-15 who may or may not have animals of their own. It can be completed in a short time and can be followed by more advanced projects designed for 4-H'ers with or without animls of their own.

Supporting Literature for this Project:

- Local Library
- Livestock or Breed Magazines
- Beef Steer Planning Guide (Publication 400-833)
- Market Lamb Guide (Publication 410-083)
- Market Hog Guide (Publication 414-001)
- 4-H Marvelous Meat! (Publication 388-746)
- Horse Science (CD-201 4-H Sourcebook $2.95)
- *The Stockman's Handbook* - Dr. M. E. Ensminger, The Interstate Printers and Publishers, Inc., Danville, Illinois

A. Name the parts

1. Hog - Write the correct number by the proper name.

____ Jowl
____ Ear
____ Face
____ Eye
____ Snout
____ Neck
____ Shoulder
____ Front Leg
____ Forearm
____ Chest
____ Fore Flank
____ Rump
____ Loin
____ Back
____ Forerib
____ Belly
____ Rear Flank
____ Ham
____ Rear Leg
____ Hock
____ Side
____ Tail
____ Feet or Toes
____ Dew Claws
____ Pastern
____ Stifle

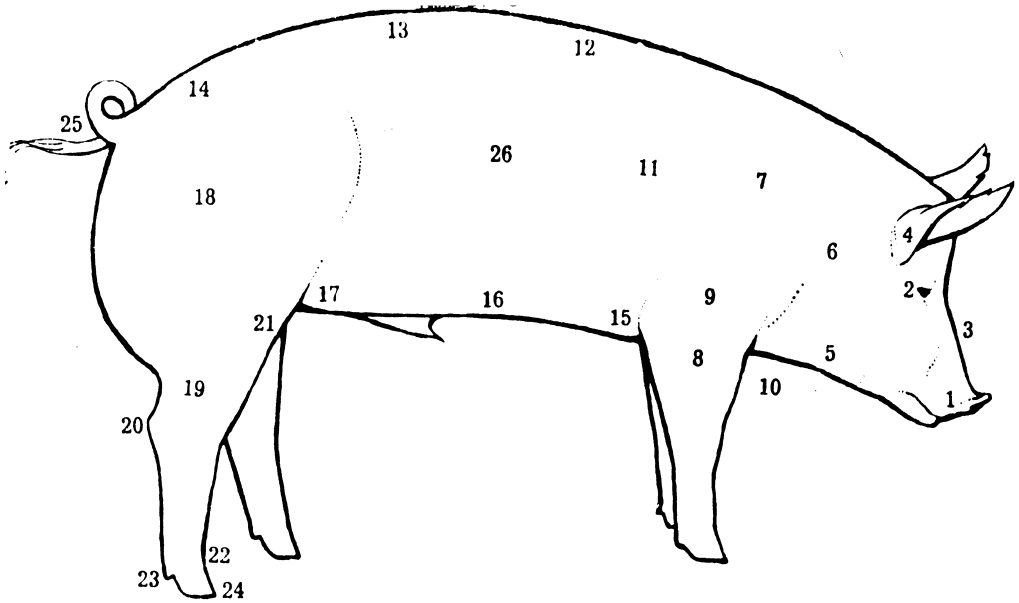

2. Sheep - Write the correct number by the proper name.

____ Breast or brisket
____ Shoulder
____ Top of shoulder
____ Neck
____ Poll
____ Forehead
____ Face
____ Muzzle
____ Forearm
____ Knee
____ Cannon
____ Back
____ Loin
____ Hip
____ Rump
____ Dock
____ Pastern
____ Dew Claw
____ Rear Flank
____ Belly
____ Foreflank
____ Middle
____ Hock
____ Leg

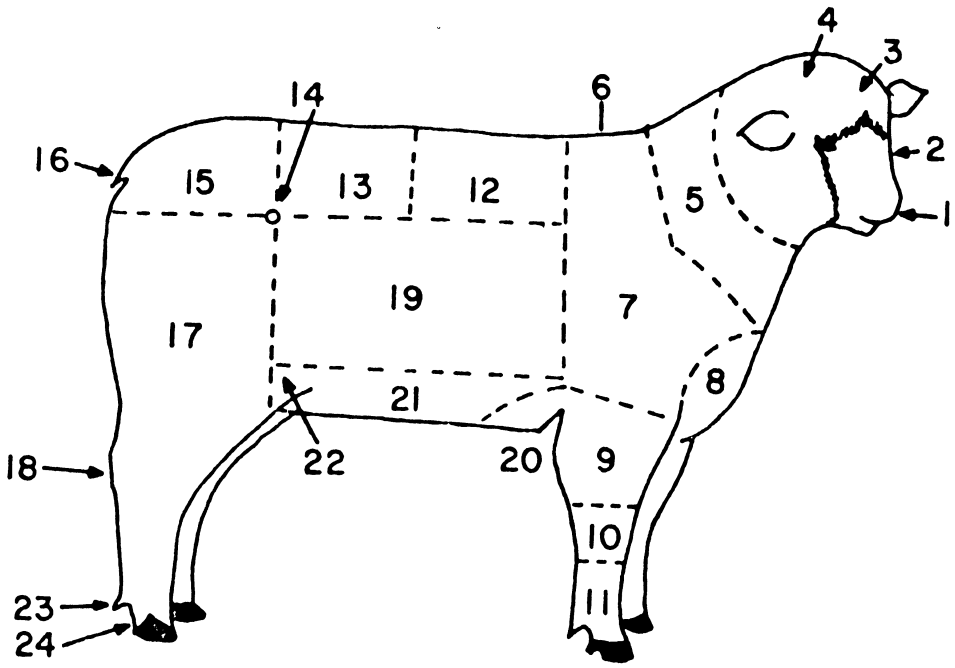

3.

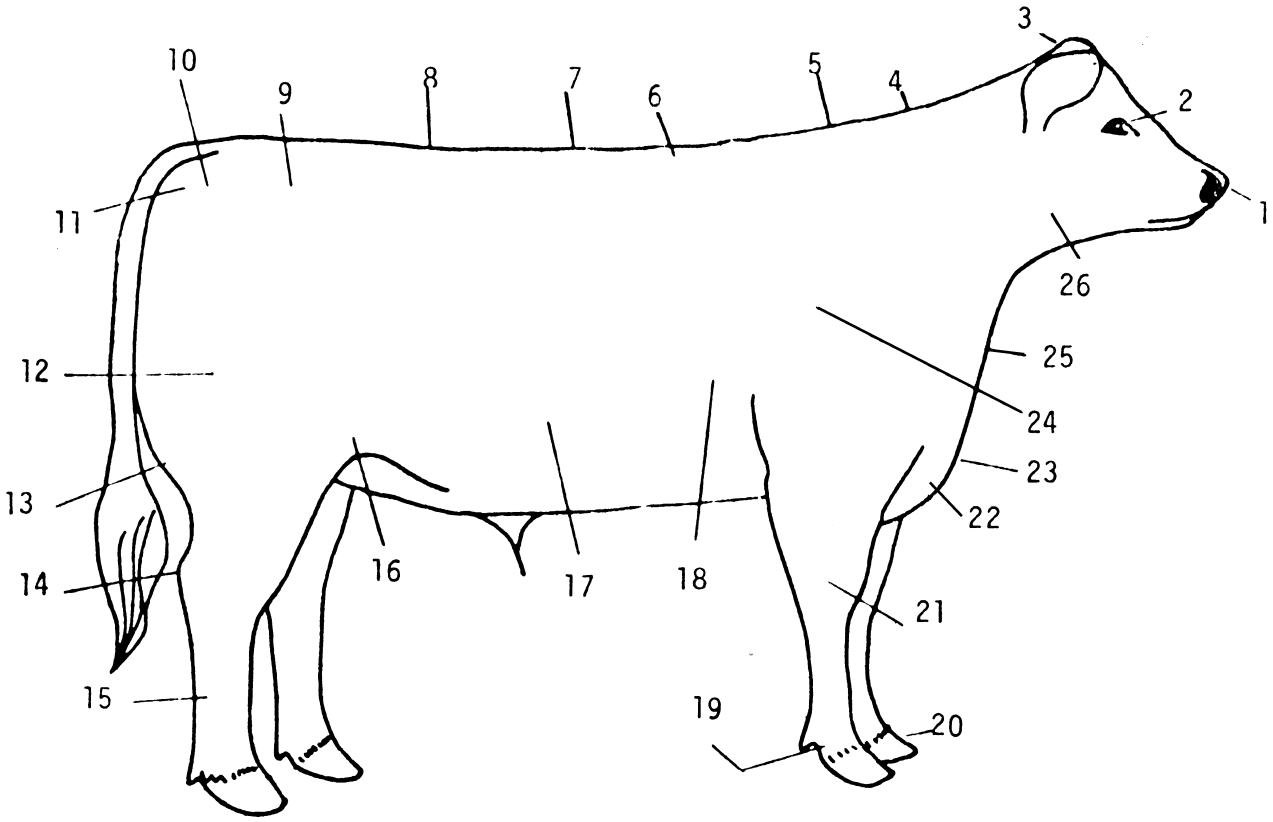

Cow - Write the correct number by the proper name.

____ Rump
____ Hook
____ Loin
____ Back
____ Crops
____ Crest
____ Neck
____ Poll
____ Eyes

____ Muzzle
____ Pins
____ Quarter
____ Twist
____ Hock
____ Leg
____ Pastern
____ Forerib
____ Middle

____ Flank
____ Hoof
____ Forearm
____ Chest
____ Brisket
____ Shoulder
____ Dewlap
____ Jaw

4.

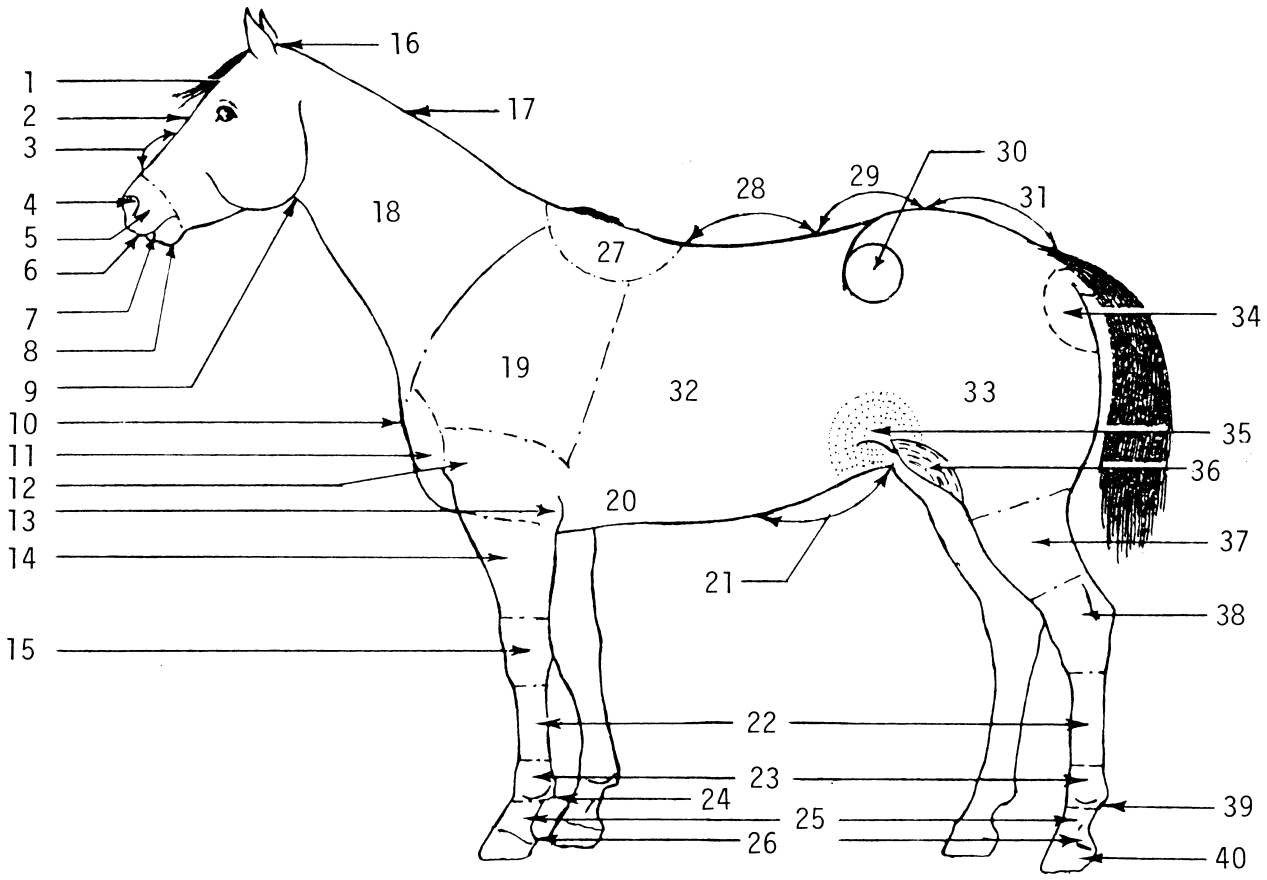

Horse - Write the correct number by the proper name.

____ Fetlock
____ Hoof
____ Forehead
____ Poll
____ Crest
____ Hock
____ Knee
____ Forearm
____ Elbow
____ Buttock
____ Flank
____ Gaskin
____ Neck
____ Arm

____ Bridge of Nose
____ Stifle
____ Cannon
____ Ankle
____ Face
____ Upper Lip
____ Withers
____ Rump
____ Point of Hip
____ Thigh
____ Shoulder
____ Nostril
____ Under Lip
____ Point at Shoulder

____ Back
____ Loin
____ Pastern
____ Abdomen
____ Throat Latch
____ Barrel
____ Girth
____ Chest
____ Muzzle
____ Lower Lip
____ Coronet
____ Fetlock

B. Name the wholesale cuts of each species

1. Cow - Write the correct number by the proper name.

____ Chuck
____ Shank
____ Flank
____ Short Loin
____ Rump
____ Fore Quarter
____ Rib
____ Brisket
____ Plate
____ Sirloin
____ Round
____ Hind Quarter

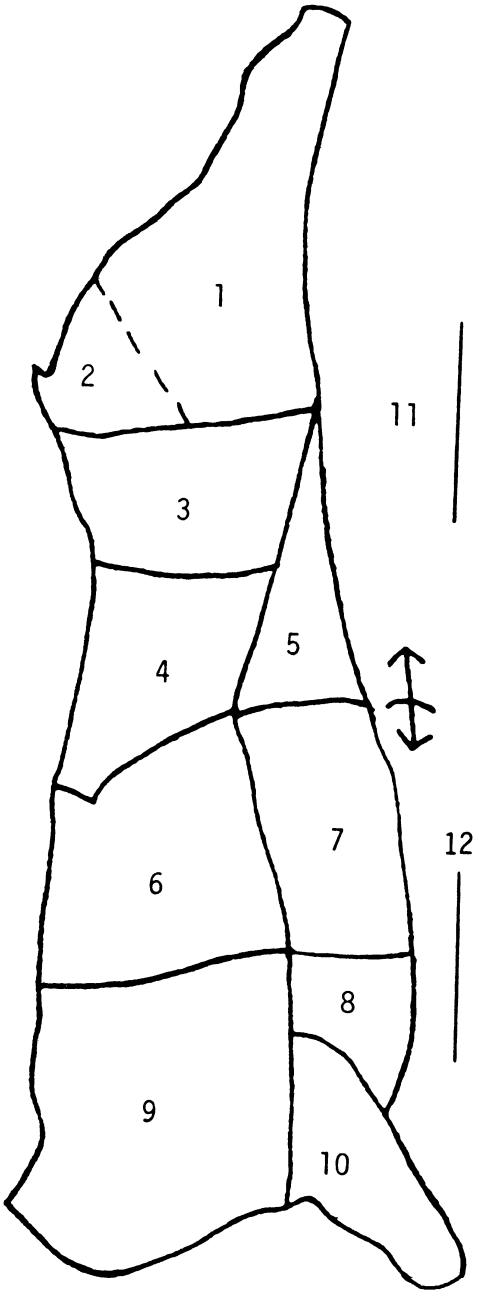

2.

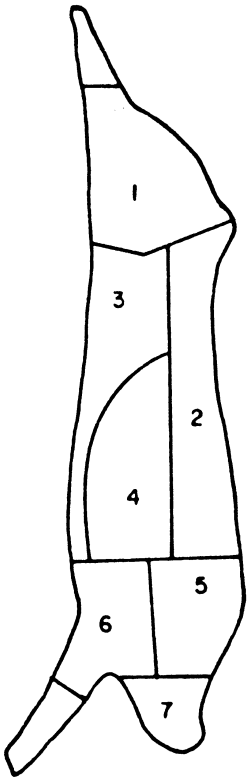

Hog - Write the correct number by the proper name.

____ Jowl
____ Ham
____ Picnic
____ Loin
____ Boston Butt
____ Belly
____ Spareribs

3.

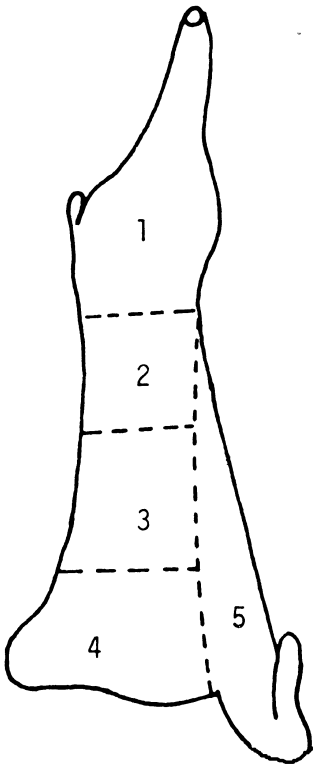

Sheep - Write the correct number by the proper name.

____ Leg
____ Breast And Shank
____ Loin
____ Shoulder
____ Rib

C. Name the parts

1.

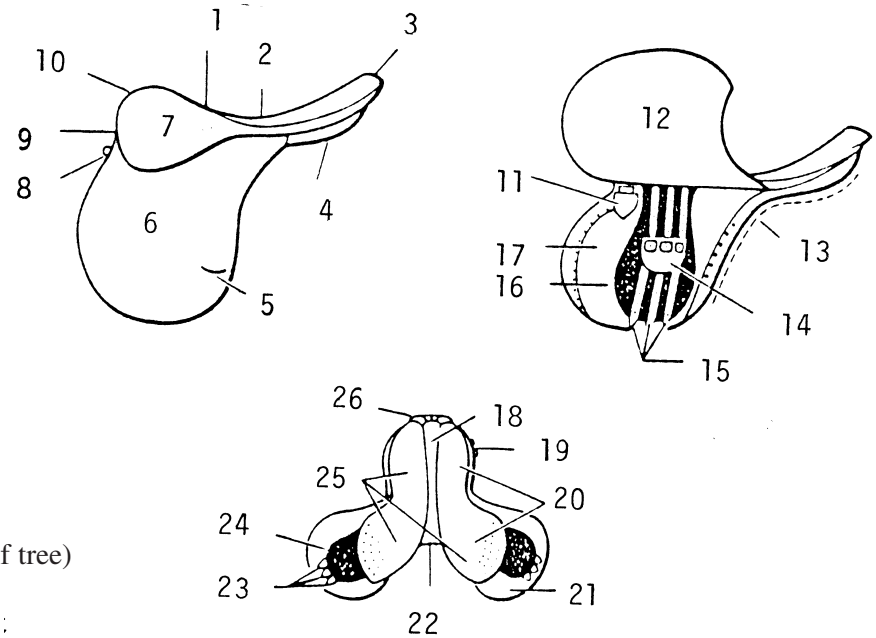

English Saddle - Write the correct number by the proper name.

____ Seat
____ Cantle
____ Billets
____ Saddle flap
____ Gullet
____ Pommel
____ Panel (full)
____ Lining (part of panel)
____ Half panels
____ Panel
____ Dee for accessories
____ Saddle flap
____ Sweat flap
____ Buckle guard
____ Twist or waist
____ Point pocket (for point of tree)
____ Cantle
____ Dees for sandwich case
____ Over-girth loop
____ Skirt
____ Stirrup bar under skirt
____ Saddle flap
____ Billets
____ Gullet
____ Lining (part of panel)
____ Sweat flap

2.

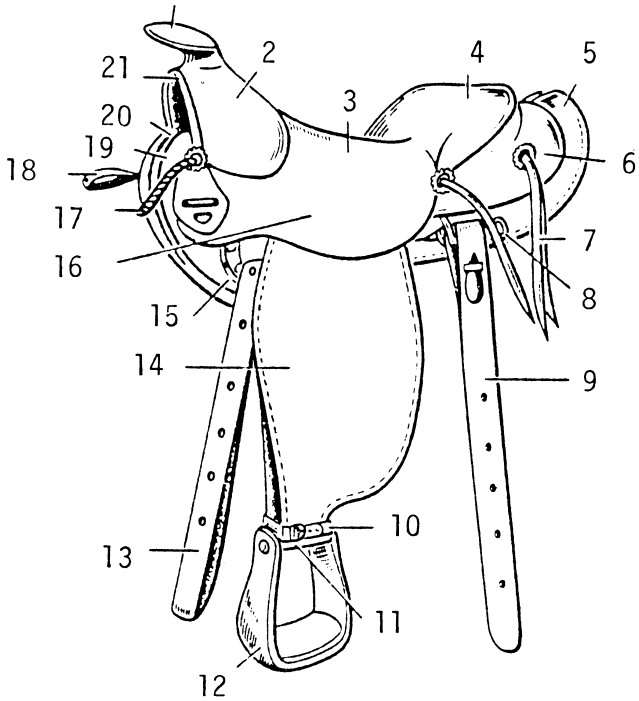

Western Saddle - Write the correct number by the proper name.

____ Lace strings
____ Seat
____ Stirrup leather keeper
____ Wool lining
____ Dee ring
____ Stirrup
____ Skirt
____ Front jockey and seat jockey, one piece
____ Pommel
____ Dee ring
____ Skirt
____ Lace string
____ Fender
____ Fork
____ Leather flank girth billet
____ Stirrup leather
____ Cantle
____ Back housing or back jockey
____ Fornt tie strap or cinch strap
____ Rope strap
____ Horn

D. Name and give the origin and a brief description of six beef breeds: (magazine pictures may be clipped and attached to this page)

1. _____

2. _____

3. _____

4. _____

5. _____

6. _____

E. Name and briefly describe four breeds of swine:

1. _____

2. _____

3. _____

4. _____

F. Name and briefly describe four breeds of sheep:

1. _____

2. _____

3. _____

4. _____

G. Name and briefly describe four breeds of horses:

1. _____
_____
_____
_____
_____

2. _____
_____
_____
_____
_____

3. _____
_____
_____
_____
_____

4. _____
_____
_____
_____
_____

H. Feeds

Concentrates are feeds that are high in energy and can be used by horses, cattle, sheep, and hogs.

Give four examples of a concentrate:

1. _____
2. _____
3. _____
4. _____

Roughages are feeds lower in food value and higher in fiber than concentrates. Beef cattle and sheep can use roughages in their diets because they have four stomachs to break down this type of feed.

Give four examples of a roughage:

1. _____
2. _____
3. _____
4. _____

I. Activities to complete (Must do at least four)

		Date Completed
1.	Visit a farm with at least two of the three species of livestock dicussed in this project.	_____
2.	Visit a stockyard or livestock sale and price the stock sold.	_____
3.	Give one talk or demonstration.	_____
4.	Read a horse, cattle, sheep, and hog breed magazine.	_____
5.	See a movie or slide set on horses, cattle, sheep, or hogs.	_____
6.	Visit a feed store and price three concentrates and three roughages.	_____

Sign this Project:

_____

4-H Member

_____

Leader

_____

Extension Agent

www.ext.vt.edu
Virginia Cooperative Extension programs and employment are open to all, regardless of race, color, religion, sex, age, veteran status, national origin, disability, or political affiliation. An equal opportunity/affirmative action employer. Issued in furtherance of Cooperative Extension work, Virginia Polytechnic Institute and State University, Virginia State University, and the U.S. Department of Agriculture cooperating. Judith H. Jones, Interim Director, Virginia Cooperative Extension, Virginia Tech, Blacksburg; Lorenza W. Lyons, Administrator, 1890 Extension Program, Virginia State, Petersburg.
VT/643/0504/500/242057/380124